Identifying Numerator and Denominators

- Fill in the table below.
- Colour the Fraction Shapes.

Fraction		Numerator	Denominators
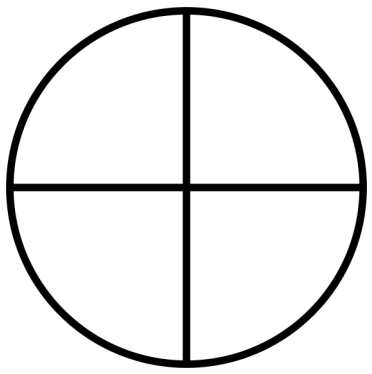	$\frac{1}{4}$		
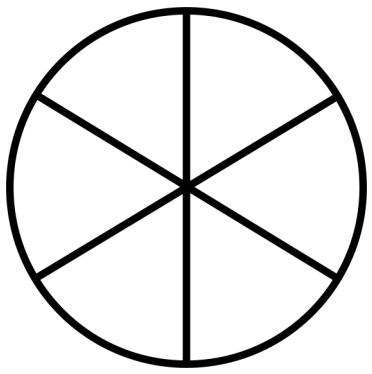	$\frac{1}{6}$		
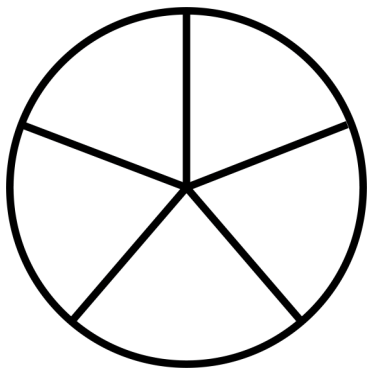	$\frac{3}{5}$		
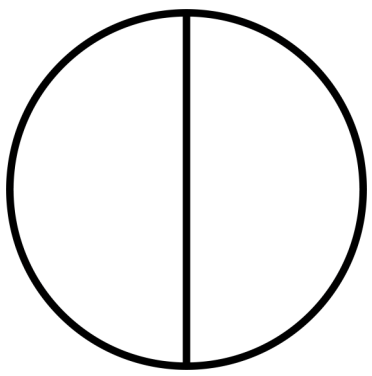	$\frac{1}{2}$		
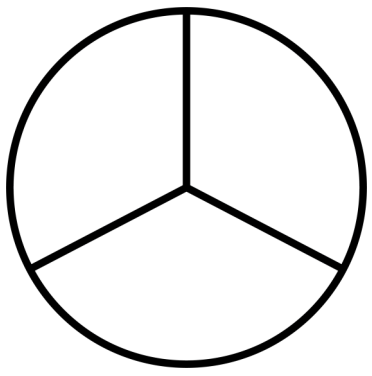	$\frac{1}{3}$		
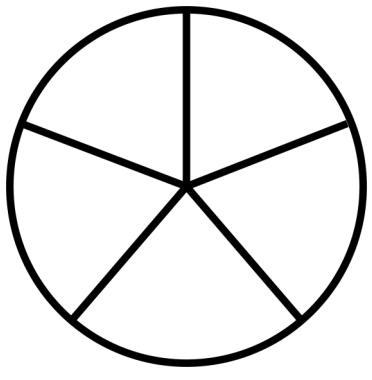	$\frac{2}{5}$		

Identifying Numerator and Denominators 2

- Fill in the table below.
- Colour the Fraction Shapes.

Fraction		Numerator	Denominators
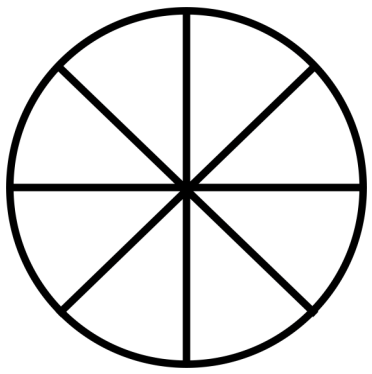	$\frac{1}{8}$		
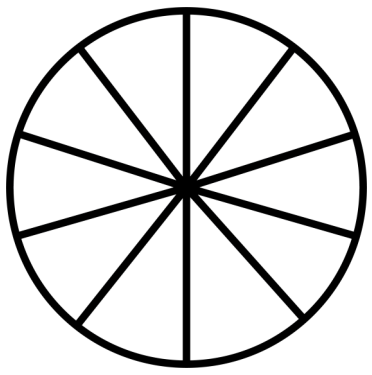	$\frac{1}{10}$		
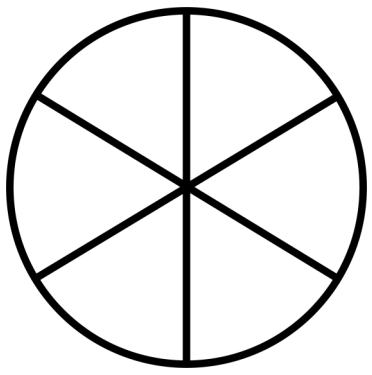	$\frac{2}{6}$		
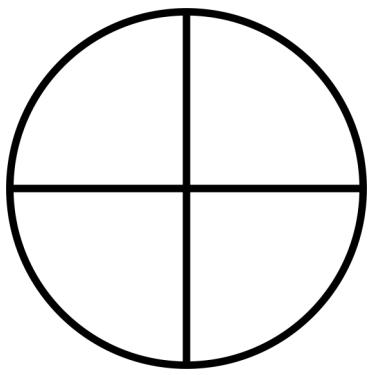	$\frac{2}{4}$		
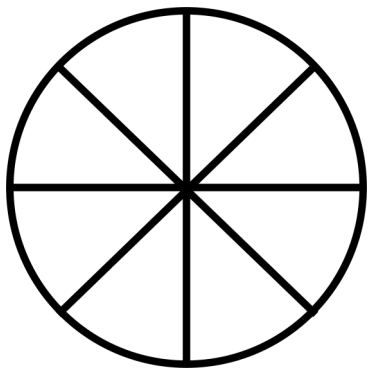	$\frac{7}{8}$		
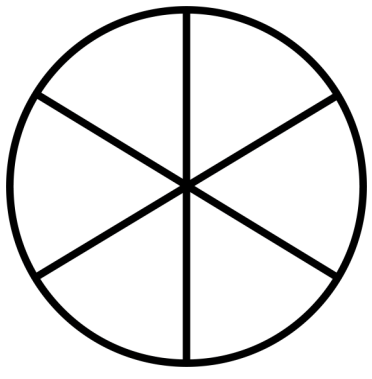	$\frac{5}{6}$		